recognise the equivalence of half and two quarters

Fluency and precision

2

Complete the table.

Shade in half	Shade in two quarters
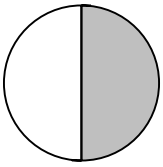	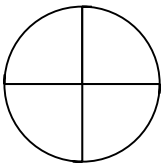
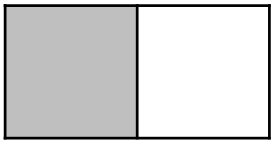	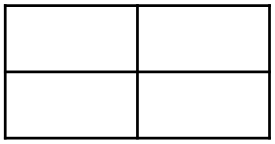
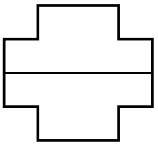	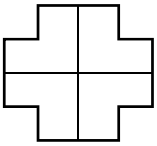
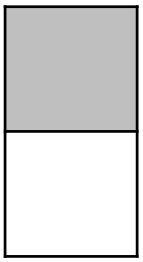	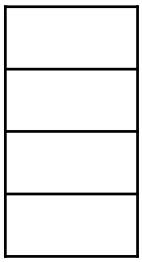
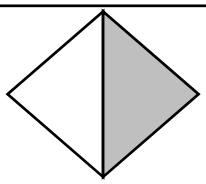	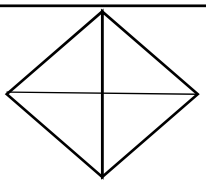

What do you notice?

recognise the equivalence of half and two quarters

Fluency and precision

2

Shade in the shapes to show the given fraction.

Shade in half	Shade in two quarters
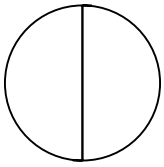	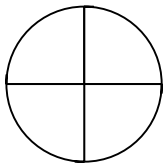
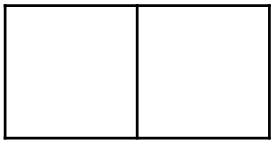	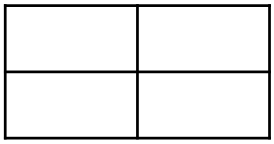
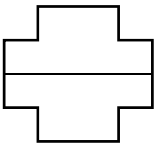	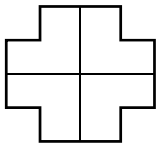
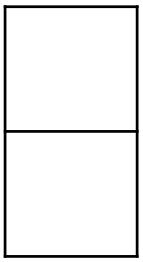	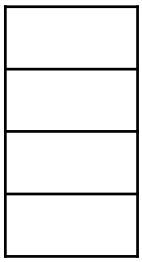
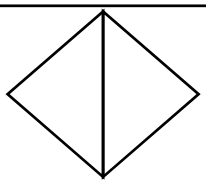	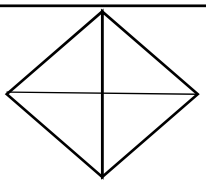

What do you notice?

recognise the equivalence of half and two quarters

Fluency and precision

3

Shade in the shapes to show the given fraction.

Shade in half	Shade in two quarters
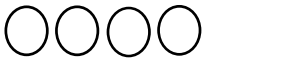	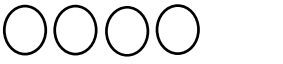
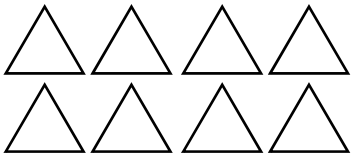	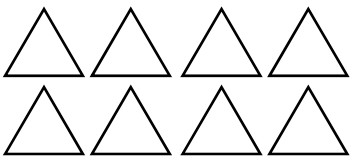
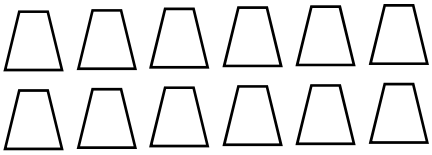	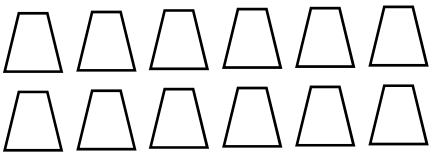
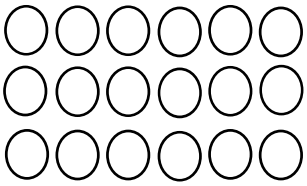	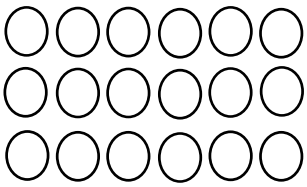
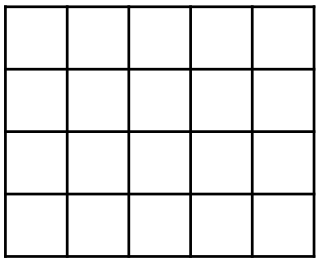	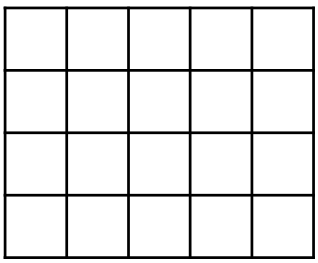

What do you notice?